Der Zahlenraum bis 10

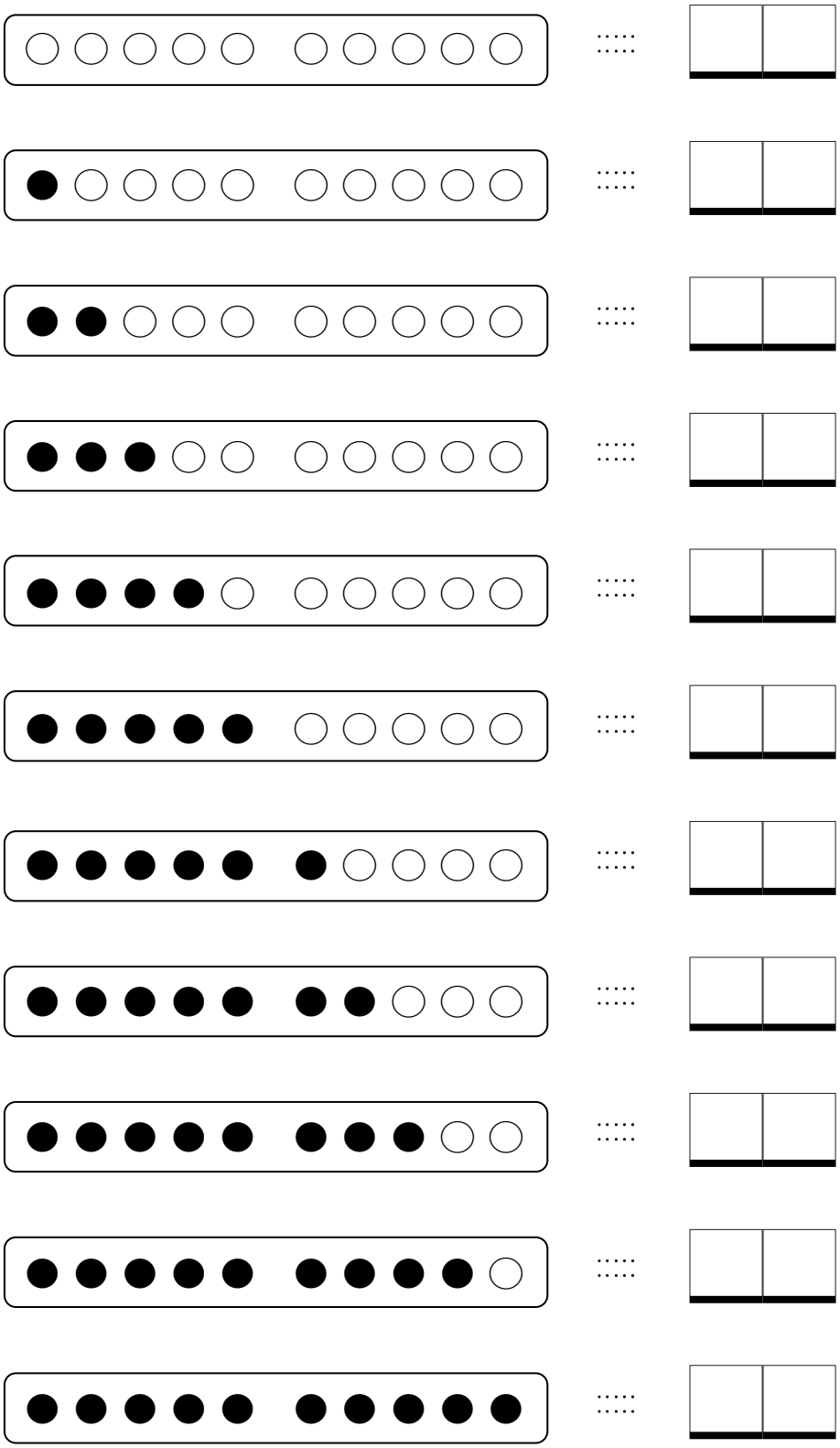

Schreibe das Gleichheitszeichen und dann die Zahl, die der Zehnerstreifen anzeigt!

Verwendete Schriftarten aus dem Eugen Traeger Verlag:
ET DN V0; ET_MVABY; ET_MDNO; ET_MVABPO

© http://www.bornoli.de